# Symbols in Aboriginal Art

Year 7 – Lines of Symmetry and Reflection

Why are symbols used in Aboriginal art?

_____

_____

_____

Write the names of each of the symbols below:

| | | |
|---|---|---|
| 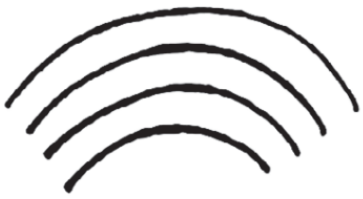 | 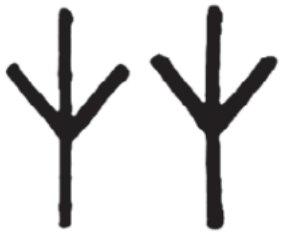 | 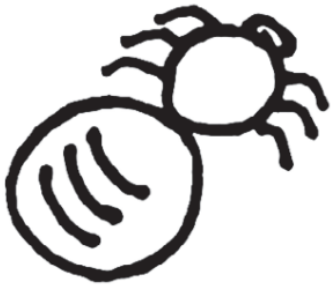 |
| 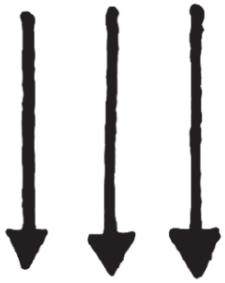 | 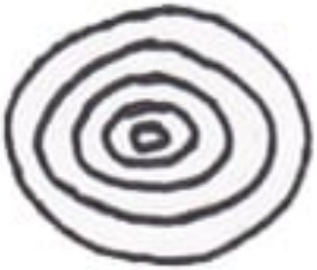 | 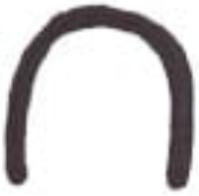 |
| 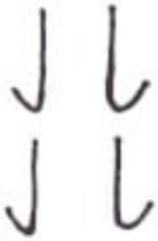 | 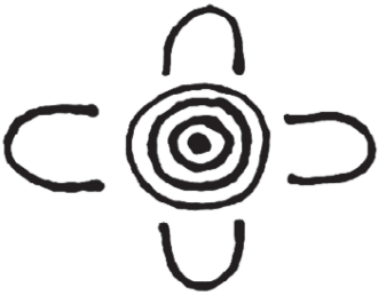 | 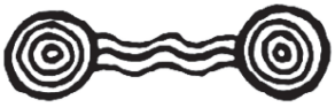 |

What is a line of symmetry?

_____

_____

*Draw lines of symmetry on each symbol and then answer the questions below.*

What symbol(s) have the most lines of symmetry?

_____

What symbol(s) have no line of symmetry?

_____

Explain the transformation known as reflection:

_____

_____

Reflect the following symbols on the given line of reflection.

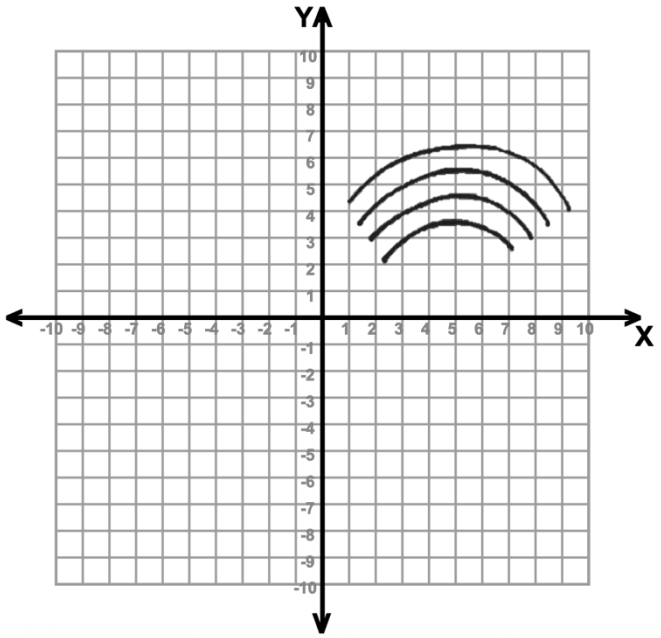


Reflect the sandhill in the x-axis

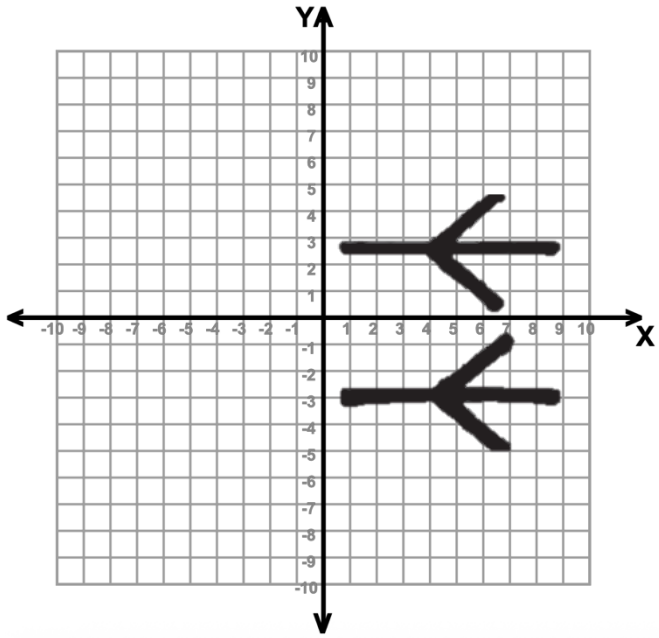


Reflect the emu tracks in the y-axis

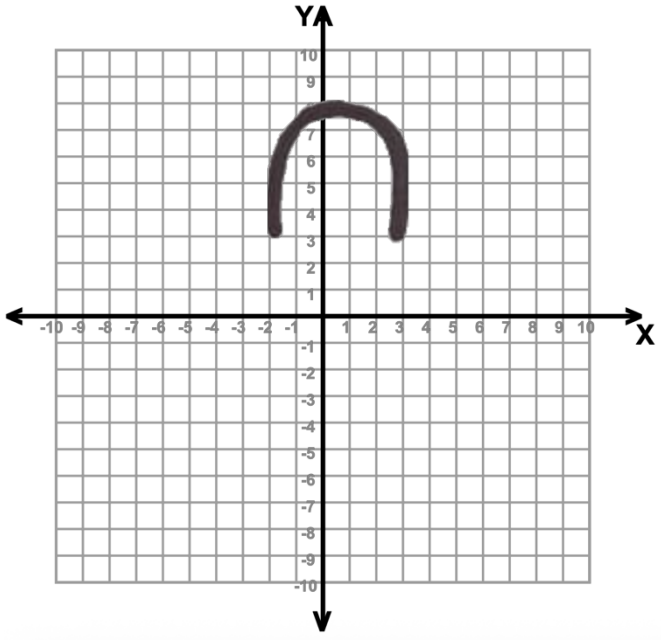


Reflect in the line y=2

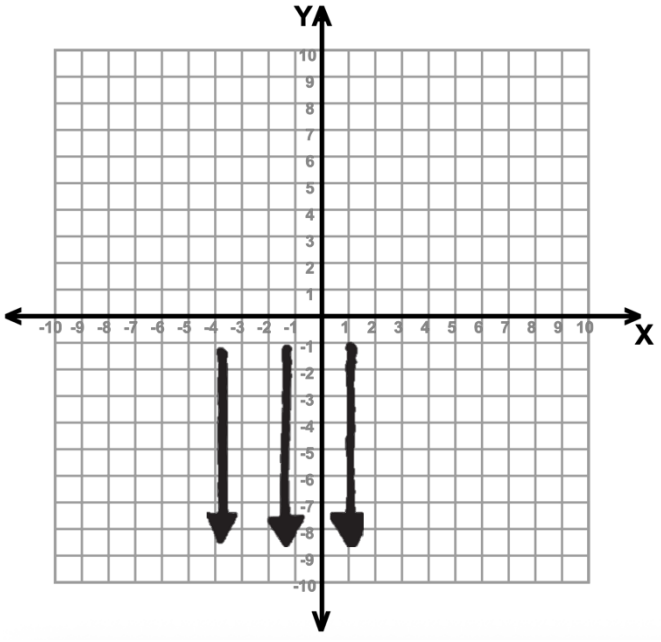


Reflect in the line x=3

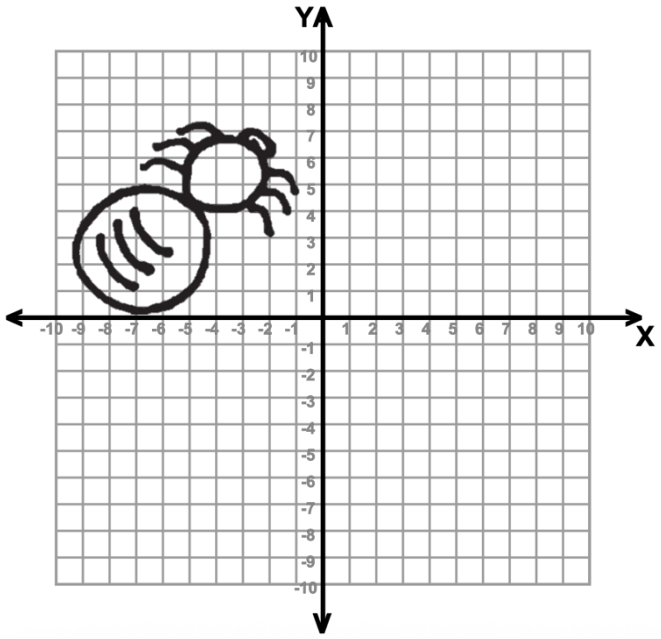


Reflect in the y-axis.

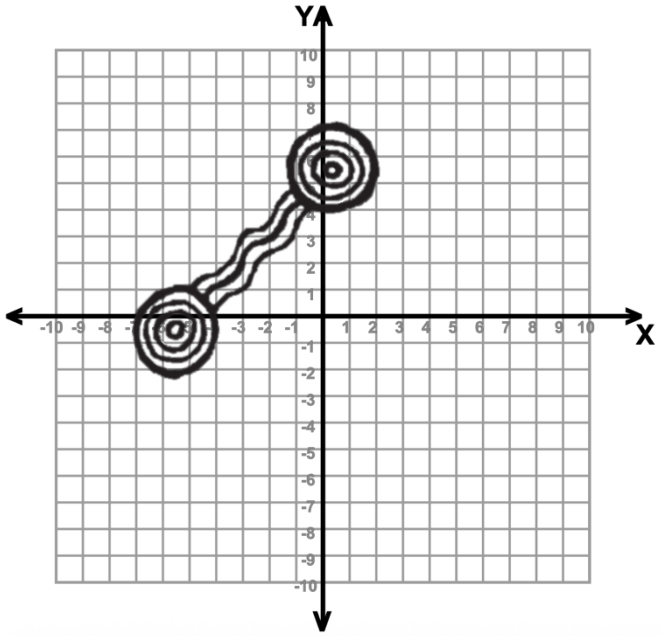


Reflect in the line y=x

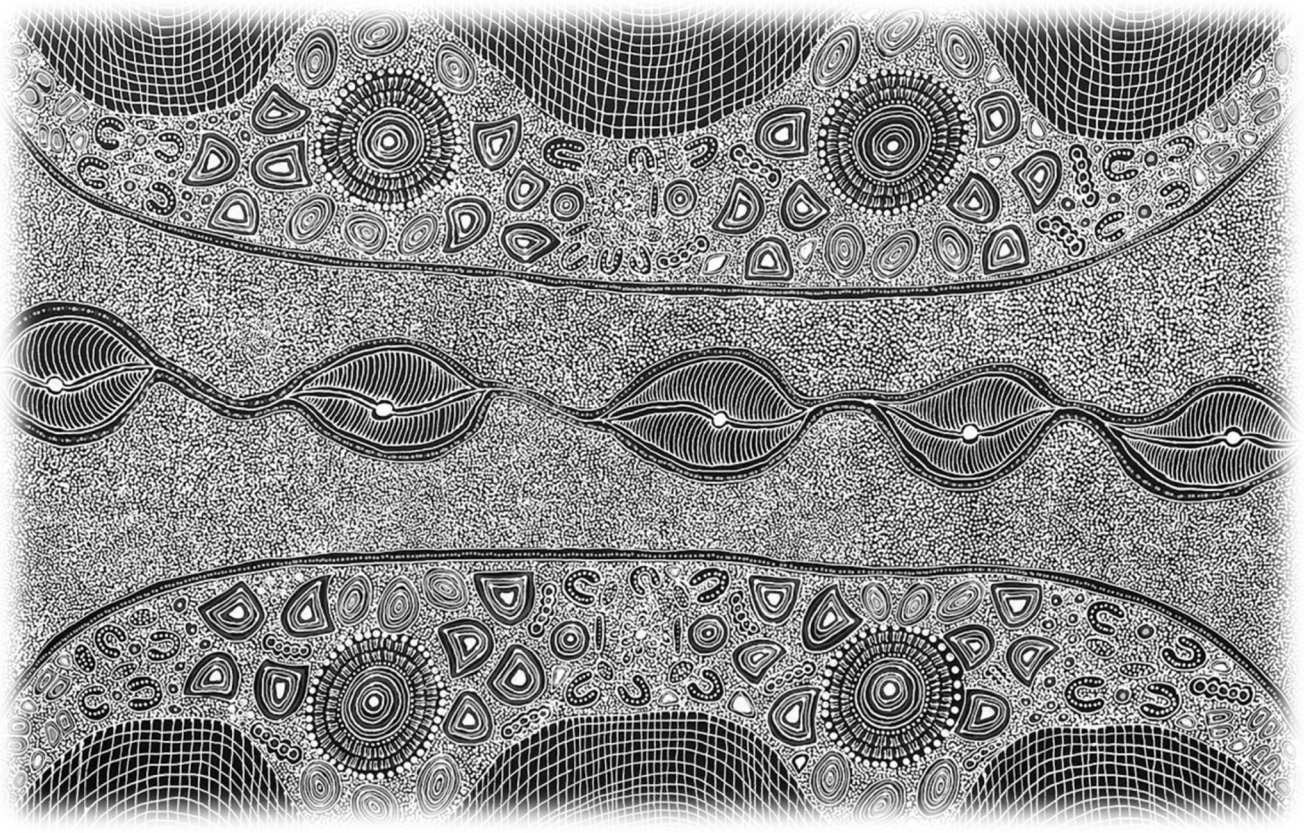

What is the name of this artwork?

_____

Who is the artist?

_____

What is this artwork about?

_____

_____

How many lines of symmetry do you see?

_____

What symbols have been used in the artwork to help tell the story?

_____

_____

_____